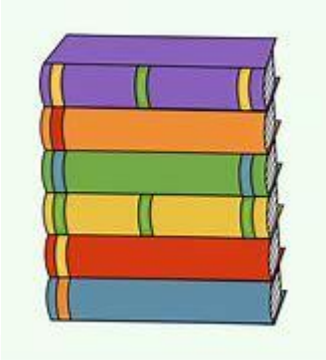

Shelf Packing 2

How many books can be stored on the shelves horizontally?

1.

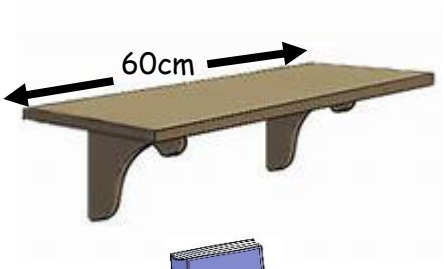

Length 6cm

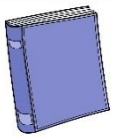

2.

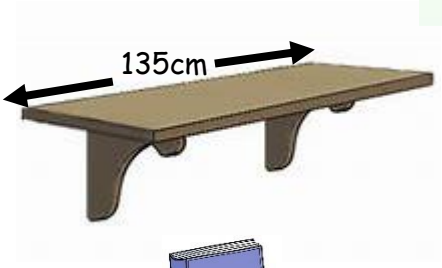

Length 12cm

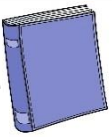

3. How many books can be placed into this bookshelf horizontally?

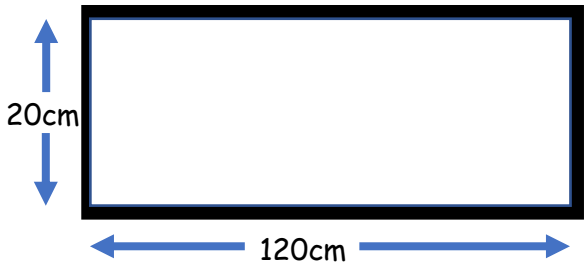

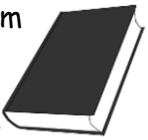

Book length 16cm

Book Width 2.5cm

4.

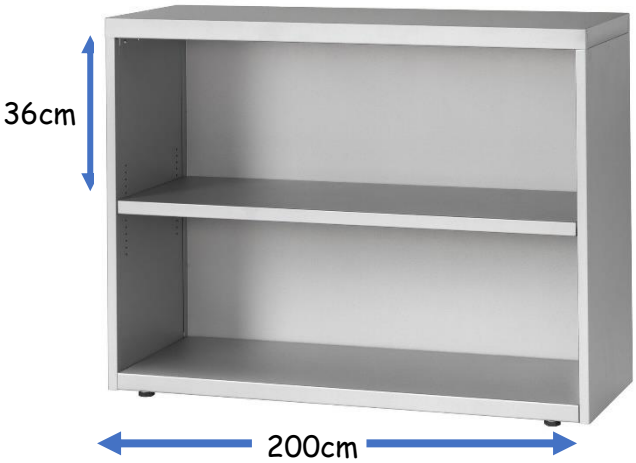

How many books can be placed into this bookshelf (note – there are now two identical shelves)

a.

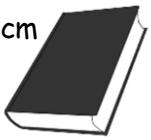

Book length 20cm

Book Width 3cm

b.

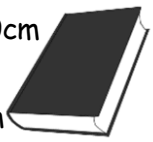

Book length 30cm

Book Width 3.5cm